Pink Cat Studio

Coordinate Graphing Easter Bunny Mystery Picture Worksheet

Practice plotting ordered pairs with this fun coordinate graphing Easter Bunny mystery picture! This activity is easy to differentiate by choosing either the first quadrant (positive whole numbers) or the four quadrant (positive and negative whole numbers) worksheet. All points are represented by whole numbers, there are no fractions or decimals. This activity is perfect for math centers, early finishers or homework.

Graphing paper, coordinates worksheets and answer keys are included.

Instructions:
Students plot the ordered pairs and draw connecting straight lines as they plot. When the word “STOP” is reached, the student should NOT connect the last point with the first in the group.

Table of Contents

First Quadrant Pages
Page 2: First Quadrant Graph paper with a grey grid (best choice so students can easily see their work)
Page 3: First Quadrant Mystery Picture Coordinates List
Page 4: First Quadrant Mystery Picture Answer Key in Color
Page 5: First Quadrant Mystery Picture Answer Key with lines only
Page 6: First Quadrant Graph paper with a black grid (use if the grey grid on page 2 does not copy well with your copier)
Four Quadrant Pages
Page 7: Four Quadrants Graph paper with a grey grid (best choice so students can easily see their work)
Page 8: Four Quadrants Mystery Picture Coordinates List
Page 9: Four Quadrants Mystery Picture Answer Key in Color
Page 10: Four Quadrants Mystery Picture Answer Key with lines only
Page 11: Four Quadrants Graph paper with a black grid (use if the grey grid on page 7 does not copy well with your copier)

Terms of Use
All content in this product is the copyrighted property of Pink Cat Studio. You are granted permission to use this product for your personal and non-commercial use. You may not sell, trade, share or redistribute this product in any way. If you have any questions regarding terms of use please contact Melissa at pinkcatstudio@gmail.com.

Teachers Pay Teachers: http://www.teacherspayteachers.com/Store/Pink-Cat-Studio
Pinterest: http://www.pinterest.com/PinkCatStudio/
Facebook: http://www.facebook.com/pages/Pink-Cat-Studio/159722300784853
Pink Cat Studio Website: http://www.pinkcatstudio.com/

Coordinate Graphing Mystery Picture - First Quadrant

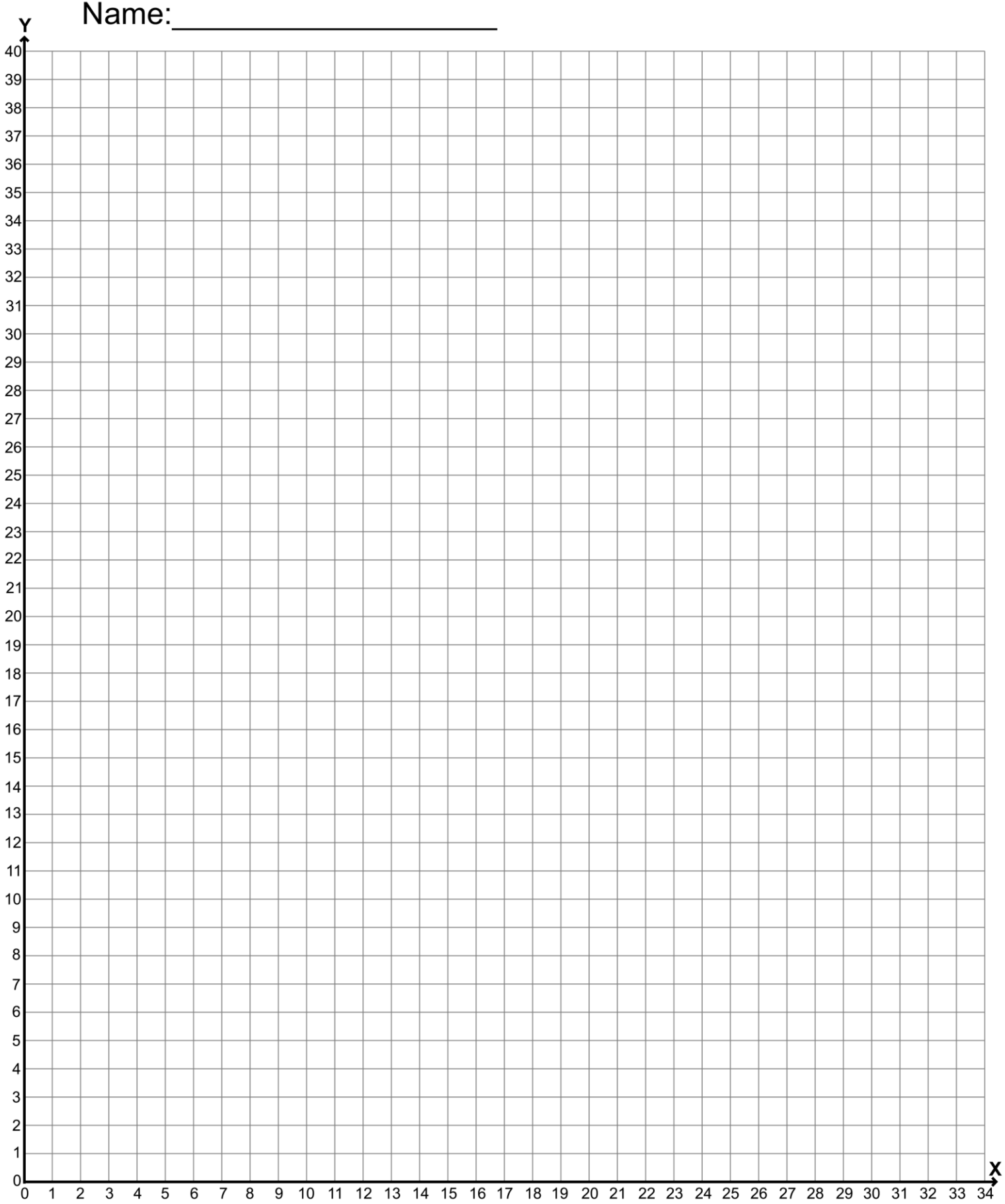

Name:_____

© Pink Cat Studio

Coordinate Graphing Mystery Picture - First Quadrant

Plot the ordered pairs and connect them with a straight line as you plot.

START
(19,25)
(20,25)
(20,27)
(19,27)
(19,25)
STOP

START
(13,14)
(14,13)
(17,13)
(18,14)
(18,15)
(17,16)
(15,16)
(14,17)
STOP

START
(11,24)
(13,24)
(13,22)
(11,22)
(11,24)
STOP

START
(27,3)
(28,5)
(28,3)
(29,4)
(30,3)
(31,4)
(32,3)
(32,5)
(33,3)
(34,4)
(34,3)
STOP

START
(18,20)
(19,19)
(20,18)
(22,17)
(25,16)
(26,16)
(26,20)
(24,22)
(21,22)
(18,20)
(16,18)
(15,16)
STOP

START
(13,10)
(12,9)
(11,9)
(10,10)
(10,11)
(11,12)
(12,12)
(13,11)
STOP

START
(16,25)
(18,25)
(18,24)
(17,23)
(16,24)
(16,25)
STOP

START
(23,14)
(23,15)
(24,16)
(26,16)
(27,15)
(27,14)
(26,13)
(24,13)
(23,14)
STOP

START
(7,4)
(6,3)
(5,5)
(5,3)
(4,4)
(3,3)
(3,5)
(2,3)
(1,4)
(0,3)
STOP

START
(7,25)
(10,24)
(10,22)
(7,21)
STOP

START
(15,22)
(16,21)
(18,21)
(19,22)
STOP

START
(18,29)
(20,38)
(25,39)
(29,37)
(31,30)
(31,29)
(29,29)
(27,30)
(24,34)
(23,35)
(21,36)
(19,31)
(20,30)
(21,31)
(23,35)
STOP

START
(27,23)
(24,23)
(24,24)
(27,25)
STOP

START
(14,13)
(14,12)
(15,10)
(17,8)
(20,7)
(22,7)
(24,8)
(25,10)
(26,13)
STOP

START
(16,3)
(17,5)
(17,3)
(18,4)
STOP

START
(27,21)
(24,22)
(24,26)
(21,29)
(13,29)
(10,26)
(10,21)
(13,19)
(17,19)
STOP

START
(14,27)
(15,27)
(15,25)
(14,25)
(14,27)
STOP

START
(25,10)
(20,11)
(17,13)
STOP

START
(11,35)
(13,31)
(14,30)
(15,31)
(13,36)
(11,35)
(10,34)
(7,30)
(5,29)
(3,29)
(3,30)
(5,37)
(9,39)
(14,38)
(16,29)
STOP

START
(23,22)
(23,24)
(21,24)
(21,22)
STOP

START
(21,29)
(24,34)
STOP

START
(7,23)
(10,23)
STOP

START
(10,34)
(13,29)
STOP

START
(14,19)
(13,16)
(13,10)
(15,6)
(15,5)
(9,7)
(7,6)
(7,3)
(9,1)
(12,1)
(15,2)
(16,3)
(16,5)
(17,7)
(18,5)
(18,3)
(19,2)
(22,1)
(25,1)
(27,3)
(27,6)
(25,7)
(19,5)
(19,6)
(20,7)
STOP

EAMP1 © Pink Cat Studio

Easter Bunny Mystery Picture - EAMP1

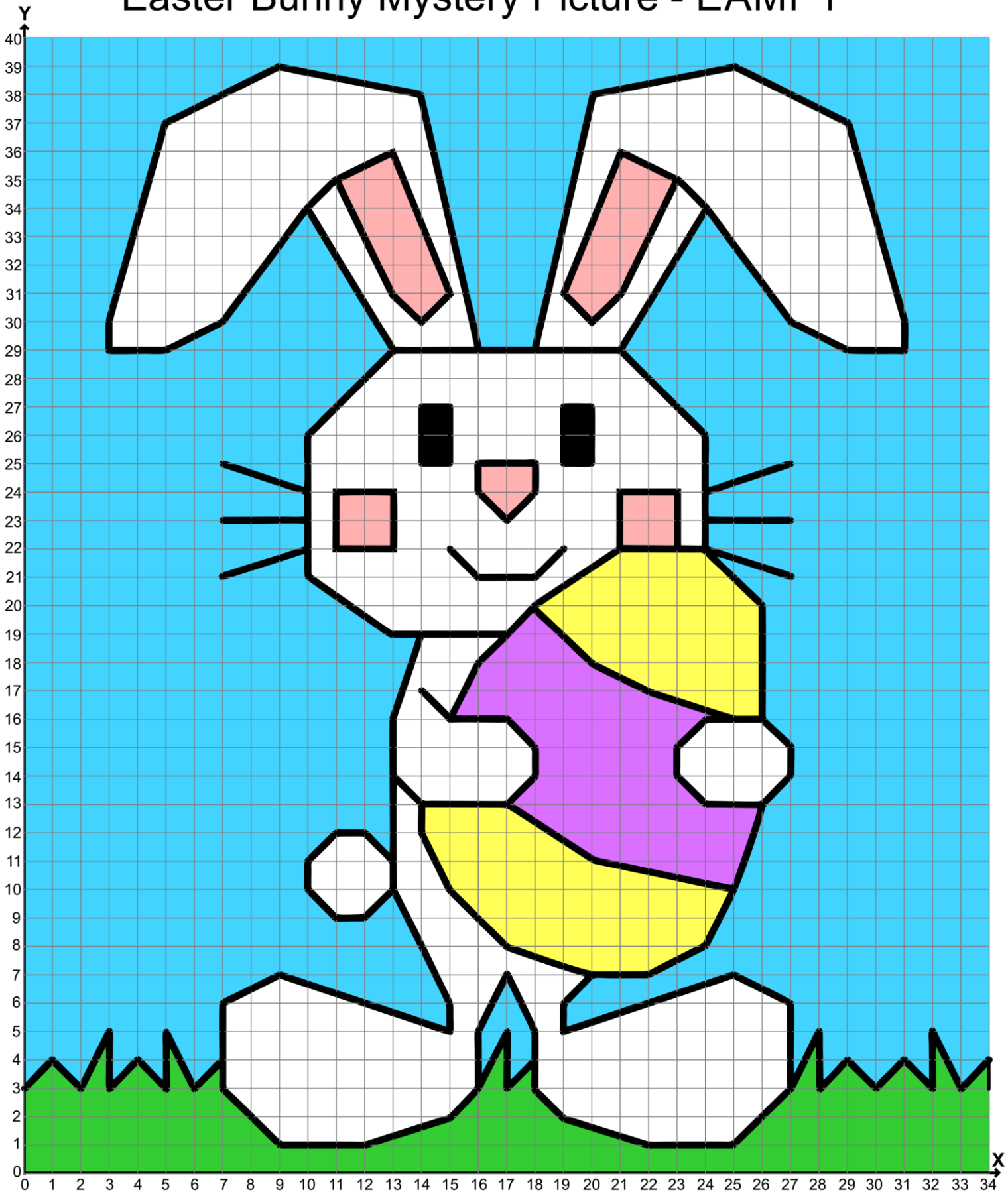

EAMP1 © Pink Cat Studio

Easter Bunny Mystery Picture - EAMP1

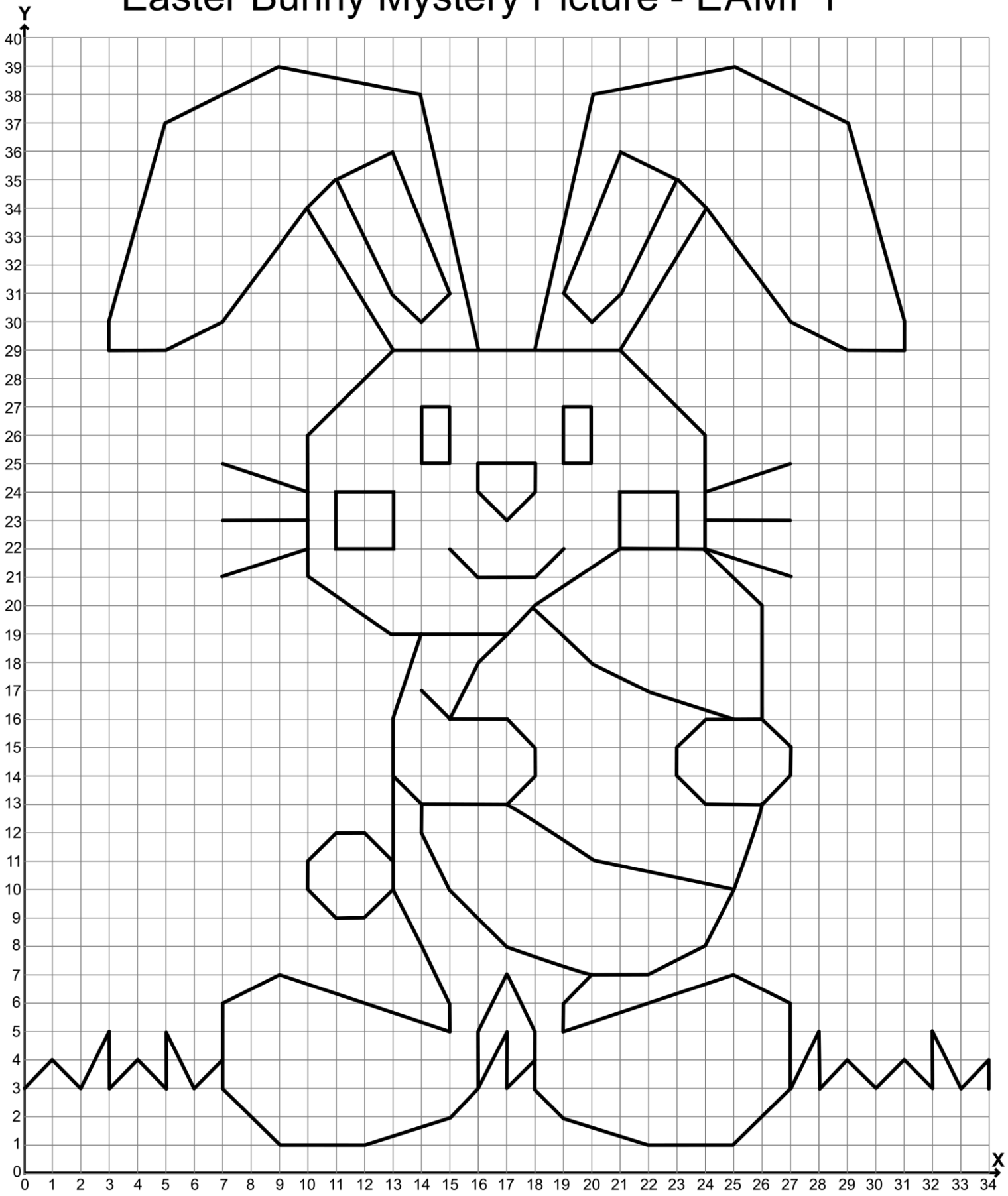

EAMP1 © Pink Cat Studio

Coordinate Graphing Mystery Picture - First Quadrant

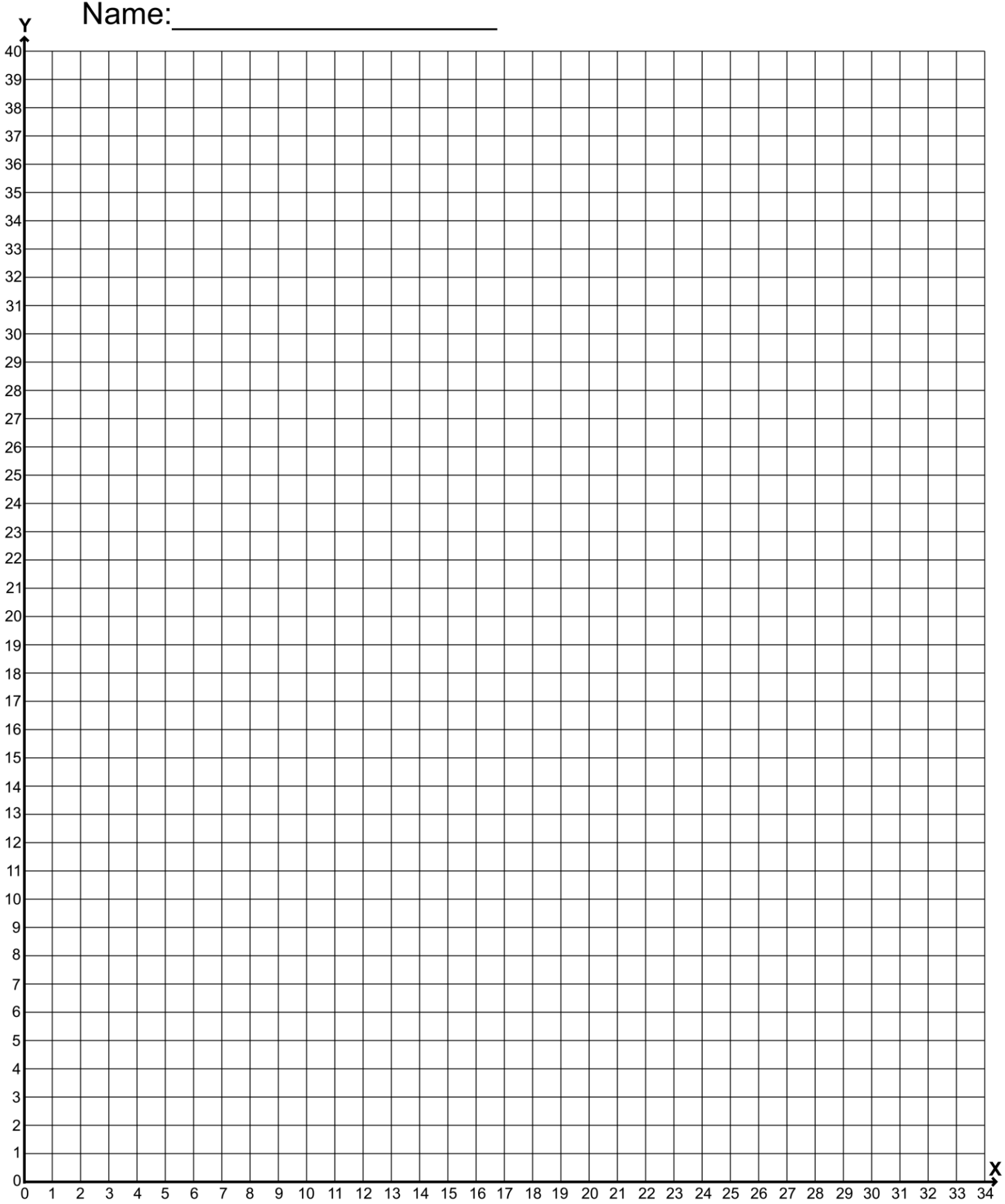

Name:_____

© Pink Cat Studio

Coordinate Graphing Mystery Picture - Four Quadrants

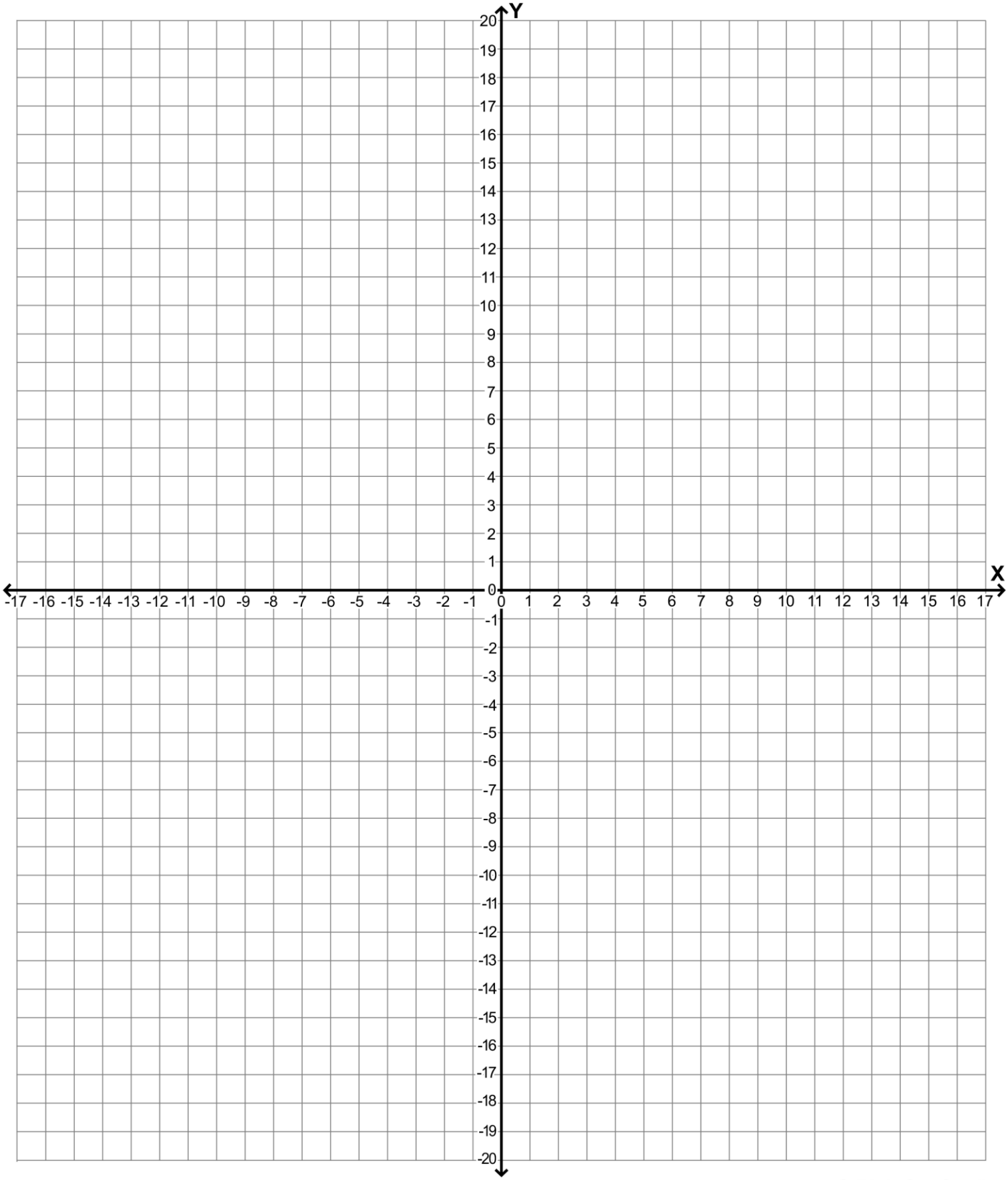

Name:_____

© Pink Cat Studio

Coordinate Graphing Mystery Picture - Four Quadrants

Plot the ordered pairs and connect them with a straight line as you plot.

START
(2,5)
(3,5)
(3,7)
(2,7)
(2,5)
STOP

START
(-4,-6)
(-3,-7)
(0,-7)
(1,-6)
(1,-5)
(0,-4)
(-2,-4)
(-3,-3)
STOP

START
(-6,4)
(-4,4)
(-4,2)
(-6,2)
(-6,4)
STOP

START
(10,-17)
(11,-15)
(11,-17)
(12,-16)
(13,-17)
(14,-16)
(15,-17)
(15,-15)
(16,-17)
(17,-16)
(17,-17)
STOP

START
(1,0)
(2,-1)
(3,-2)
(5,-3)
(8,-4)
(9,-4)
(9,0)
(7,2)
(4,2)
(1,0)
(-1,-2)
(-2,-4)
STOP

START
(-4,-10)
(-5,-11)
(-6,-11)
(-7,-10)
(-7,-9)
(-6,-8)
(-5,-8)
(-4,-9)
STOP

START
(-1,5)
(1,5)
(1,4)
(0,3)
(-1,4)
(-1,5)
STOP

START
(6,-6)
(6,-5)
(7,-4)
(9,-4)
(10,-5)
(10,-6)
(9,-7)
(7,-7)
(6,-6)
STOP

START
(-10,-16)
(-11,-17)
(-12,-15)
(-12,-17)
(-13,-16)
(-14,-17)
(-14,-15)
(-15,-17)
(-16,-16)
(-17,-17)
STOP

START
(-10,5)
(-7,4)
(-7,2)
(-10,1)
STOP

START
(-2,2)
(-1,1)
(1,1)
(2,2)
STOP

START
(1,9)
(3,18)
(8,19)
(12,17)
(14,10)
(14,9)
(12,9)
(10,10)
(7,14)
(6,15)
(4,16)
(2,11)
(3,10)
(4,11)
(6,15)
STOP

START
(10,3)
(7,3)
(7,4)
(10,5)
STOP

START
(-3,-7)
(-3,-8)
(-2,-10)
(0,-12)
(3,-13)
(5,-13)
(7,-12)
(8,-10)
(9,-7)
STOP

START
(-1,-17)
(0,-15)
(0,-17)
(1,-16)
STOP

START
(10,1)
(7,2)
(7,6)
(4,9)
(-4,9)
(-7,6)
(-7,1)
(-4,-1)
(0,-1)
STOP

START
(-3,7)
(-2,7)
(-2,5)
(-3,5)
(-3,7)
STOP

START
(8,-10)
(3,-9)
(0,-7)
STOP

START
(-6,15)
(-4,11)
(-3,10)
(-2,11)
(-4,16)
(-6,15)
(-7,14)
(-10,10)
(-12,9)
(-14,9)
(-14,10)
(-12,17)
(-8,19)
(-3,18)
(-1,9)
STOP

START
(6,2)
(6,4)
(4,4)
(4,2)
STOP

START
(4,9)
(7,14)
STOP

START
(-10,3)
(-7,3)
STOP

START
(-7,14)
(-4,9)
STOP

START
(-3,-1)
(-4,-4)
(-4,-10)
(-2,-14)
(-2,-15)
(-8,-13)
(-10,-14)
(-10,-17)
(-8,-19)
(-5,-19)
(-2,-18)
(-1,-17)
(-1,-15)
(0,-13)
(1,-15)
(1,-17)
(2,-18)
(5,-19)
(8,-19)
(10,-17)
(10,-14)
(8,-13)
(2,-15)
(2,-14)
(3,-13)
STOP

EAMP1 © Pink Cat Studio

Easter Bunny Mystery Picture - EAMP1

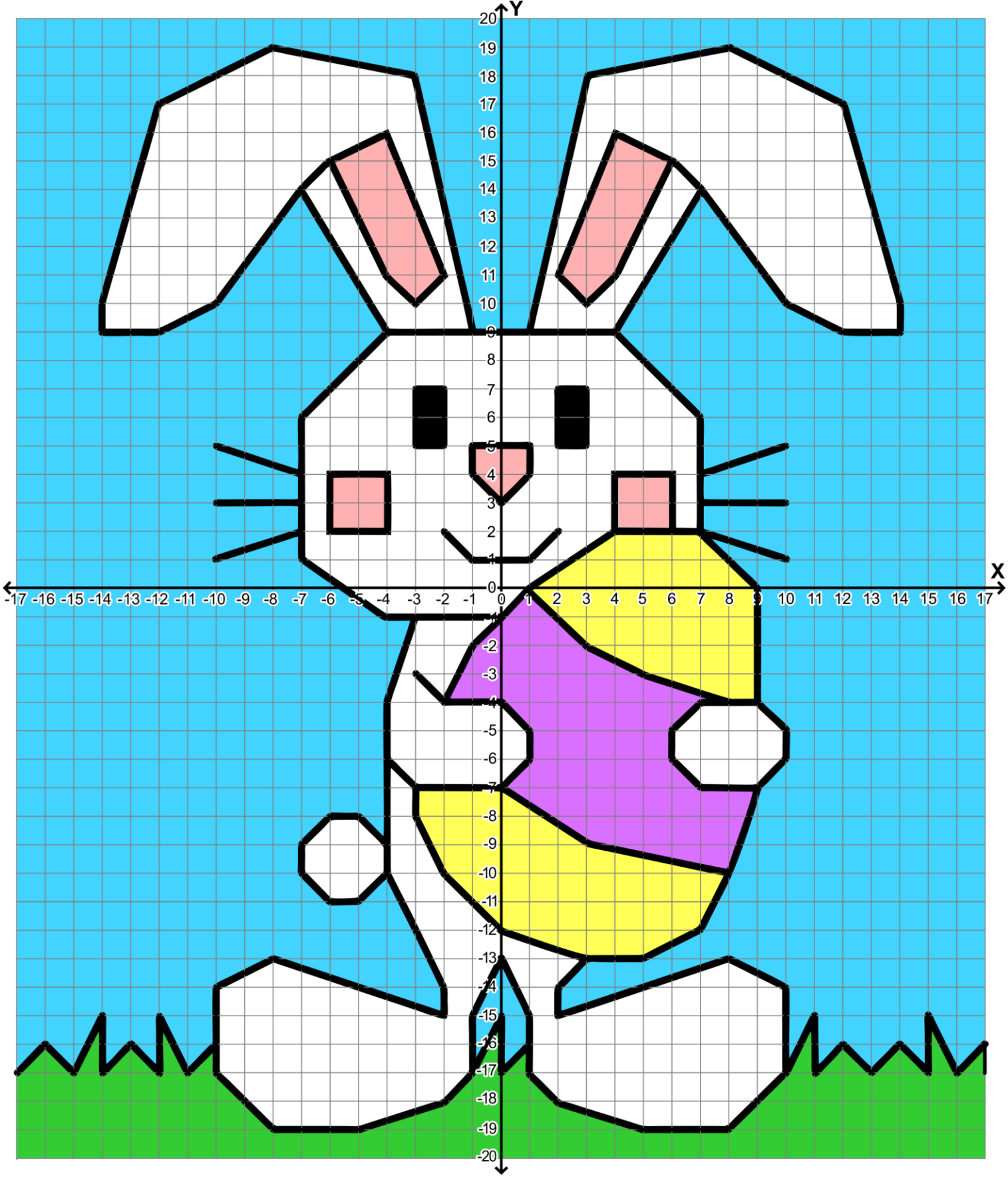

EAMP1 © Pink Cat Studio

Easter Bunny Mystery Picture - EAMP1

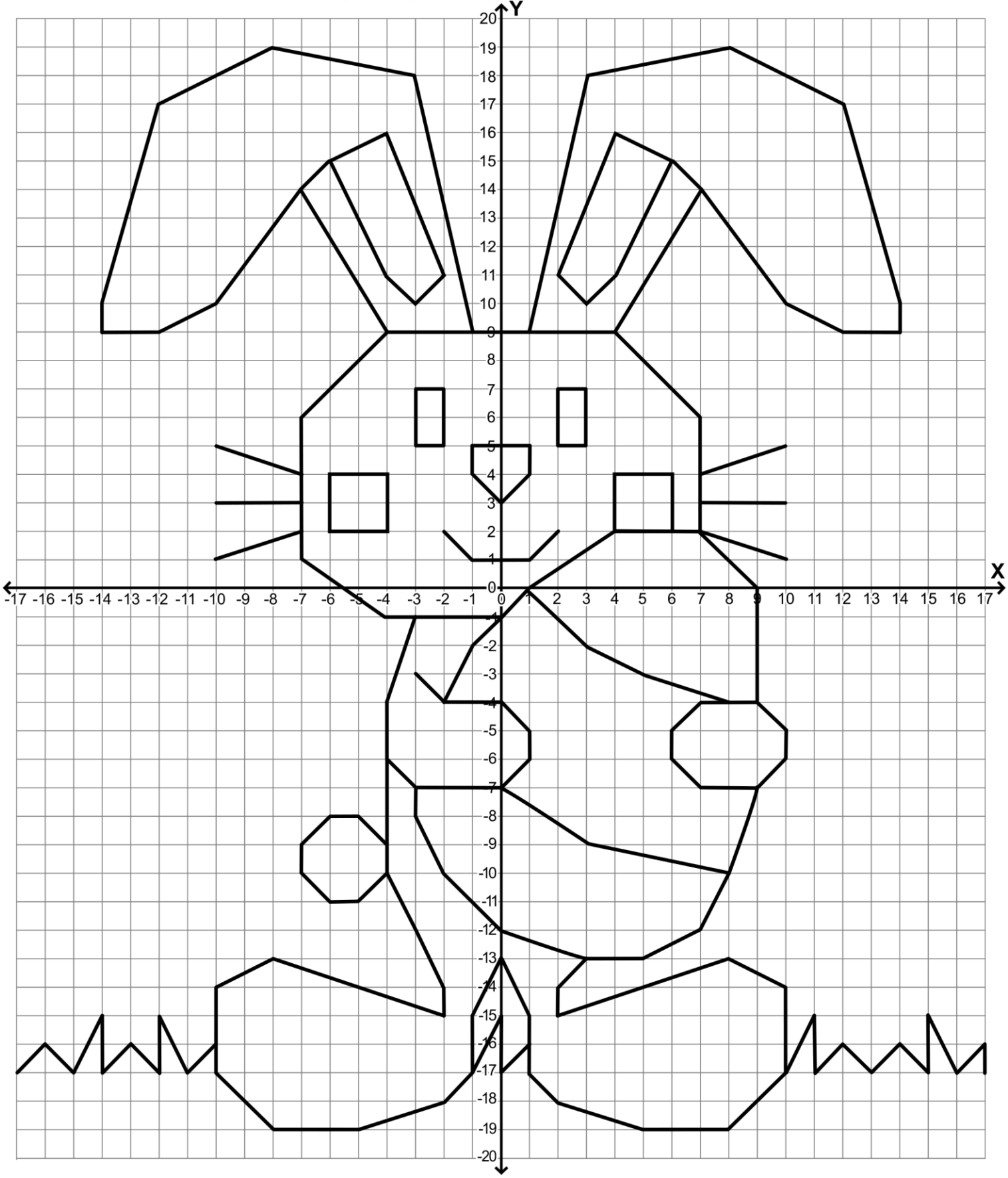

EAMP1 © Pink Cat Studio

Coordinate Graphing Mystery Picture - Four Quadrants

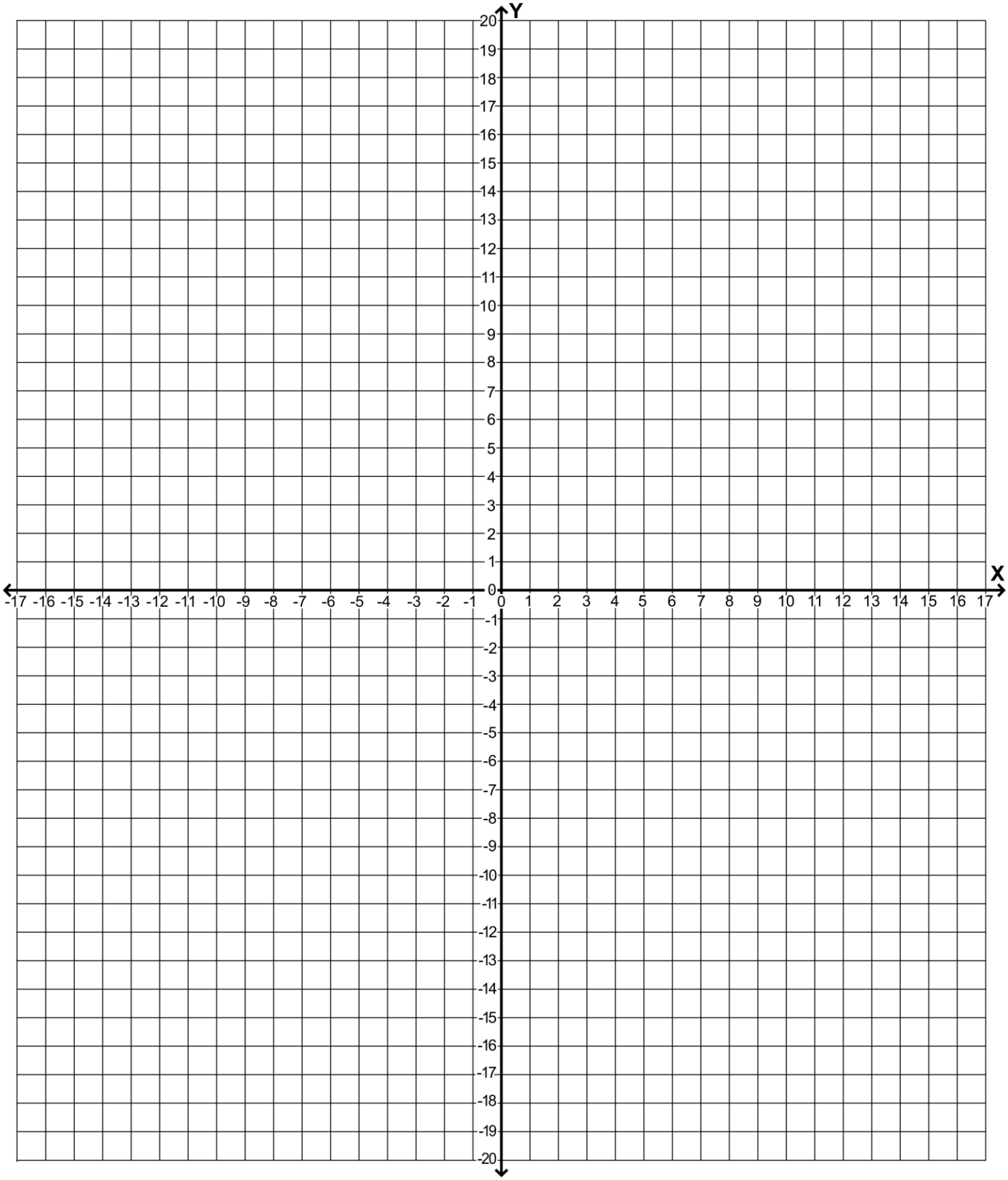

Name:_____

© Pink Cat Studio